وزارة التربية والتعليم العالي المديرية العامة للتربية دائرة الامتحانات	امتحانات شهادة الثانوية العامة فرع علوم الحياة	دورة سنة 2003 الاستثنائية
	مسابقة في الفيزياء المدة : ساعتان	الاسم : الرقم :

This exam is formed of three obligatory exercises in three pages numbered from 1 to 3. The use of non-programmable calculators is allowed.

<u>First Exercise</u> (6 points) Graphical study of energy exchange

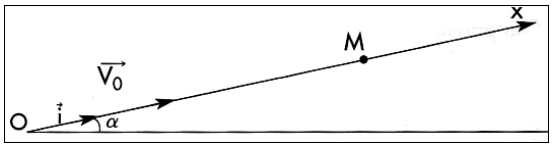

Consider an inclined plane that makes an angle α with the horizontal ($\sin\alpha = 0.2$) and a marble (B) of mass m = 100 g, taken as a particle. We intend to study the energy exchange between the system (marble, Earth) and the surroundings.

To do that, the marble (B) is given, at the instant $t_o = 0$, the velocity $\vec{V_o} = V_o\vec{i}$ along the line of greatest slope OX. Given $V_o = 4\ m.s^{-1}$ and $g = 10\ m/s^2$.

The horizontal plane through point O is taken as the gravitational potential energy reference.

A- The forces of friction are supposed negligible.

1- Determine the value of the mechanical energy M.E of the system (marble, Earth).

2- At the instant t, the marble passes through a point M of abscissa OM = x. Determine, as a function of x, the expression of the gravitational potential energy $P.E_g$ of the system (marble, Earth) when the marble passes through M.

3-a) Trace, on the same system of axes, the curves representing the variations of the energies M.E and $P.E_g$ as a function of x.

Scale: - on the axis of abscissas: 1 cm represents 1 m;

- on the axis of energy: 1 cm represents 0.2 J.

b) Determine, using the graph, the speed of the marble for x = 3 m.

c) Determine, using the graph, the value of x_m of x for which the speed of (B) is zero.

B-1. In reality, the speed of the marble becomes zero at a point of abscissa x = 3 m. The forces of friction are no longer negligible. Calculate then the work done by the forces of friction between x = 0 and x = 3 m.

2. The system (marble, Earth) thus exchanges energy with its surroundings. In what form and by how much?

<u>Second Exercise</u> (7 points) Responseof an RC series circuit

The object of this exercise is to distinguish the response of an RC series circuit when we apply across its terminals a constant voltage, from its response when it carries a constant current.

A- Case of a constant voltage

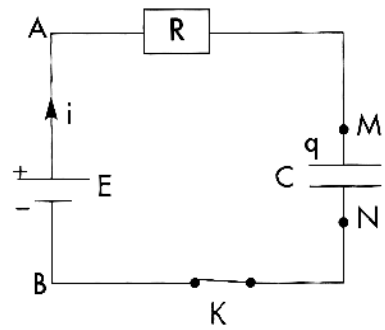

The circuit of the adjacent figure allows us to charge the capacitor of capacitance $C = 10\ \mu F$ through a resistor of resistance $R = 100\ k\Omega$, under a constant voltage $E = 9V$. Take the instant $t = 0$ the instant when the switch K is closed.

1- Denote by $u_C = u_{MN}$, the instantaneous value of the voltage across the terminals of the capacitor.

a- Show that the differential equation in u_C is of the form:

$$u_C + RC\frac{du_C}{dt} = E$$

b- Knowing that the solution of this equation has the form: $u_C = A(1 - e^{-\frac{t}{\tau}})$ determine A and τ.

c-Trace the shape of the curve that gives the variation of u_C as a function of time.

2- a- Determine the expression of the voltage $u_R = u_{AM}$ as a function of time.

b- Trace, on the same system of axes, the shape of the curve giving the variation of u_R as a function of time.

3- What is the value of the interval if time t_A at the end of which u_C becomes practically 9V?

B- Case of a constant current

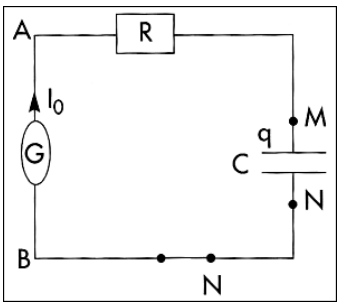

The preceding capacitor being discharged is to be recharged through the same resistor by a generator giving a constant current $I_o = 0.1$ mA.

1-a- Show that the charge q can be written, in SI, in the form $q = 10^4 \times t$.

b- The voltage $u_R = u_{AM}$ across the resistor remains constant. Determine its value.

c- Trace the shape of the graph representing u_R.

2-a- Determine the expression of the voltage $u_C = u_{MN}$ as a function of time.

b- Trace the shape of the graph representing u_C.

c- Determine the time interval t_B needed for the voltage u_C to attain the value 9 V.

C- Conclusions

1- Using the preceding graphs, specify the case where the voltage across the capacitor attains, in the steady state, a limiting value.

2- A camera is equipped with a flash that is formed of the preceding RC circuit. We intend to take the largest number of photos in a given time interval. To do so we have to charge the capacitor. Which one of the two preceding charging modes is more convenient? Why?

<u>Third exercise</u> (6 ½ points) The isotope $^{7}_{3}Li$ of lithium

As all the other chemical elements, the isotope $^{7}_{3}Li$ has properties that distinguish it from other chemical elements.

The object of this exercise is to show evidence of some properties of the isotope $^{7}_{3}Li$.

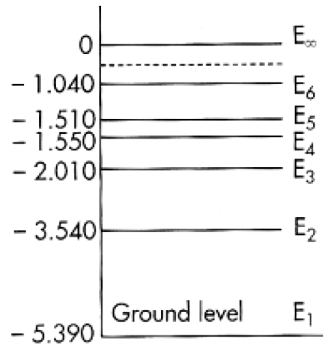

A- Emission spectrum of the lithium atom

The adjacent figure represents the energy levels of the lithium atom.

1-Calculate, in joule, the energy (E_1) of the atom when it is in the ground state and (E_5) when it is in the fifth state.

2-During the downward transition (de-excitation) from different energy levels to the ground level, the lithium atom emits some radiations.

a- Calculate the highest and the lowest frequency of the emitted radiations.

b- The corresponding emission spectrum is discontinuous. Why?

3- The lithium atom, being in the ground state, captures:

a- a photon whose associated radiation has a wavelength of $\lambda = 319.9$ nm. Show that the atom absorbs this photon. In what level would it be?

b- a photon of energy 6.02 eV. An electron is thus liberated. Calculate, in eV, the kinetic energy of that electron.

B- Nuclear reaction

A nucleus $^{A}_{Z}X$, at rest, is bombarded by a proton carrying an energy of 0.65 MeV; we obtain two α particles.

1- Is this nuclear reaction spontaneous or provoked? Justify your answer.

2- Determine the values of Z and A by applying the convenient conservation laws. Identify the nucleus X.

3- Calculate the mass defect due to this reaction and deduce the corresponding energy liberated.

4- Knowing that the two obtained α particles have the same kinetic energy E. Calculate E.

Given: $h = 6.62 \times 10^{-34}$ J x s; $c = 3 \times 10^{8}$ m.s^{-1}; 1 eV = 1.6×10^{-19} J;

1 u = 931.5 MeV/c^{2};

mass of the nucleus of lithium: m (Li) = 7.01435 u;

mass of the a particle: m(α) = 4.00150 u;

mass of a proton: m_p = 1.00727 u.